MINISTRY OF EDUCATION
PRIMARY ENGAGEMENT PROGRAMME
GRADE ONE-TERM 2
SUBJECT: MATHEMATICS
WEEK- 4 LESSON 4
TOPIC: EVEN NUMBERS

NAME: _____ **DATE:** _____

TIPS/FACTS: Even numbers are numbers that can be divided by 2 exactly.

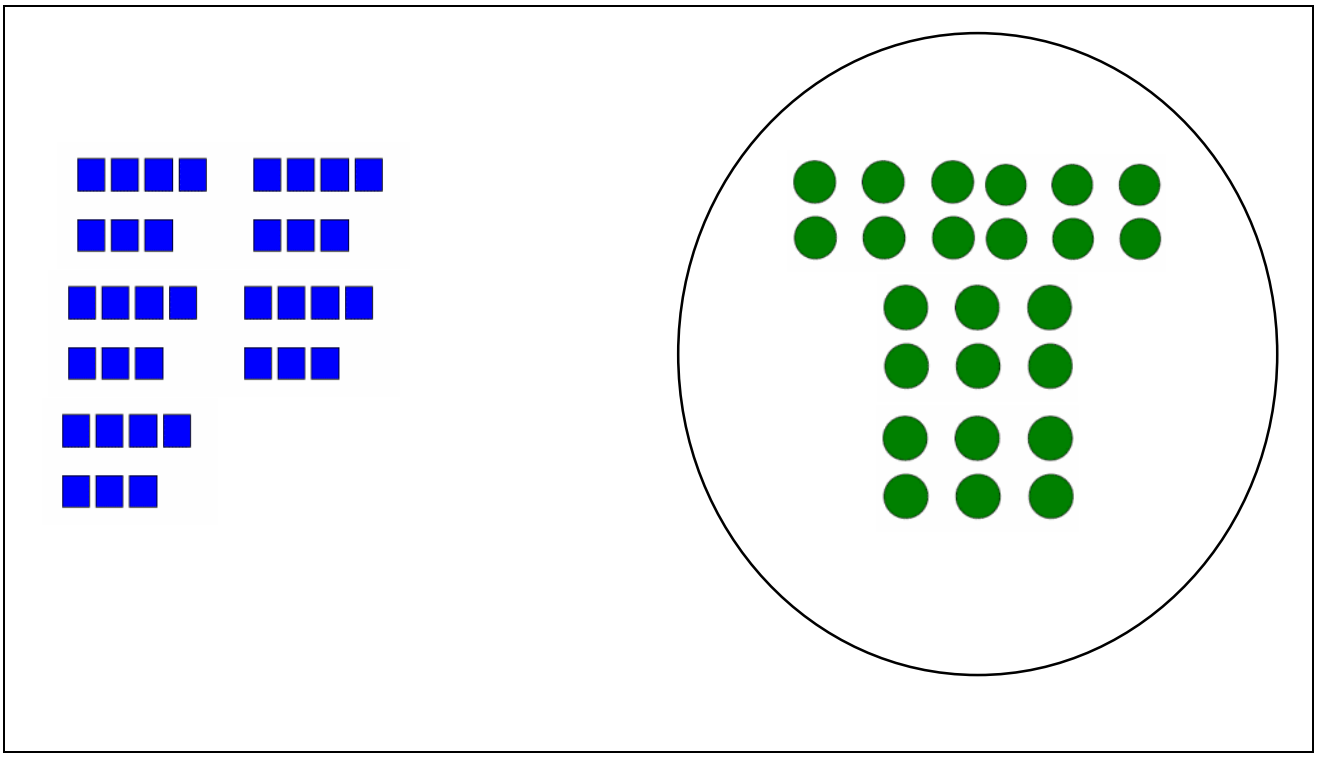

PRACTICE EXAMPLES: Count then circle the set of objects that is an even number.

ON YOUR OWN:

Circle the set of objects that is an even number in each row.

(A)

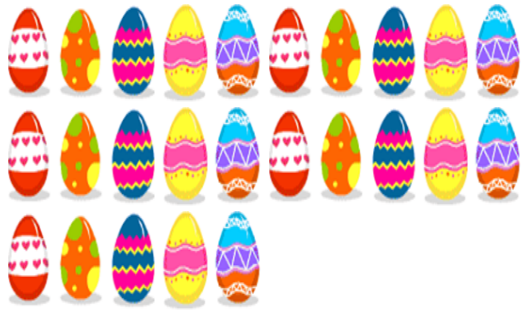

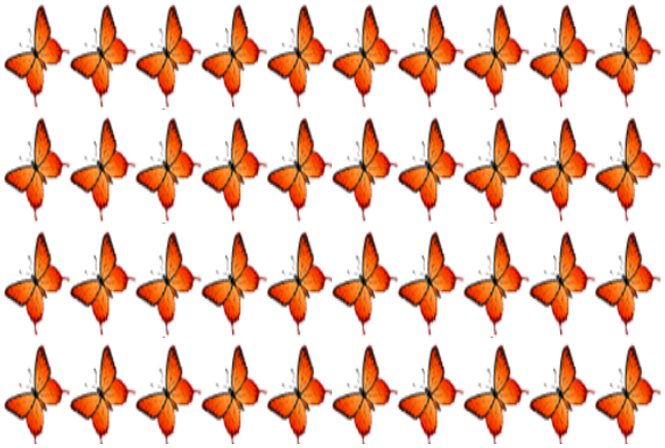

(B)

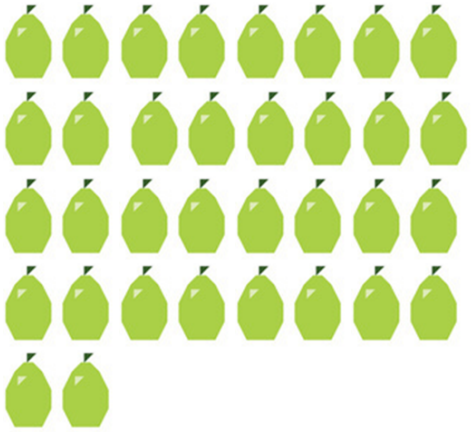

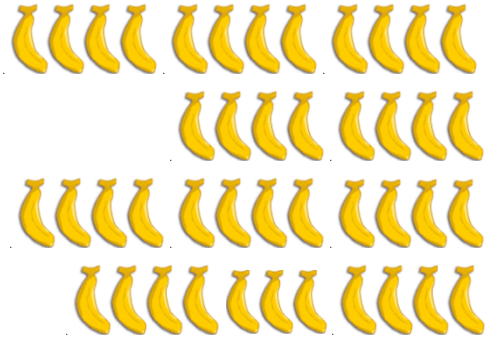

(C)

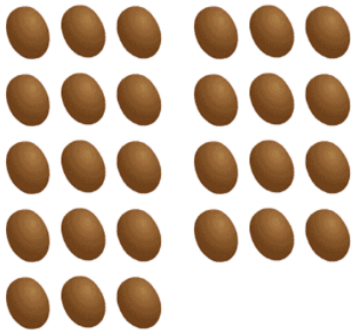

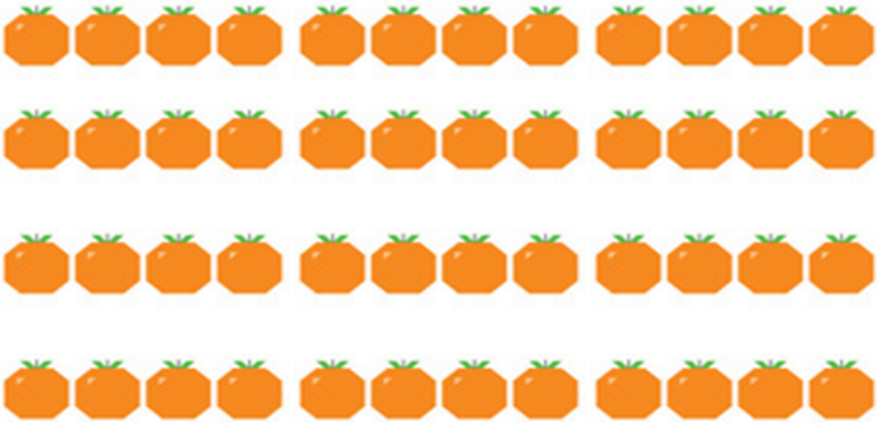

HOMEWORK:

Circle the set of objects that has even numbers

(a)	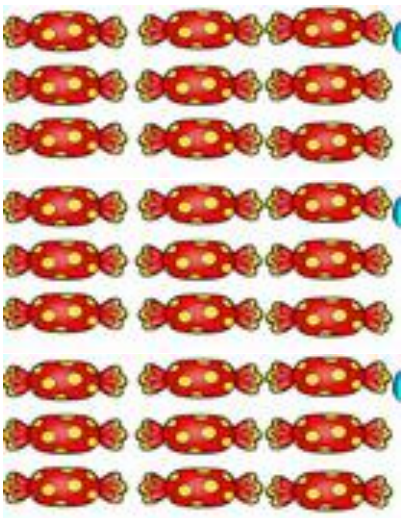 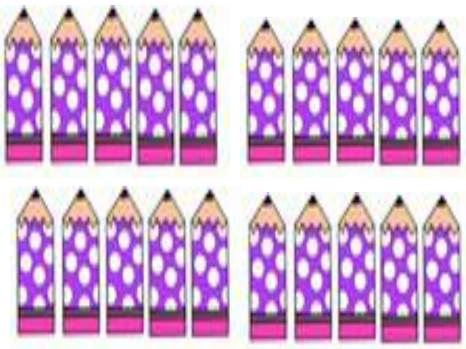

(b)	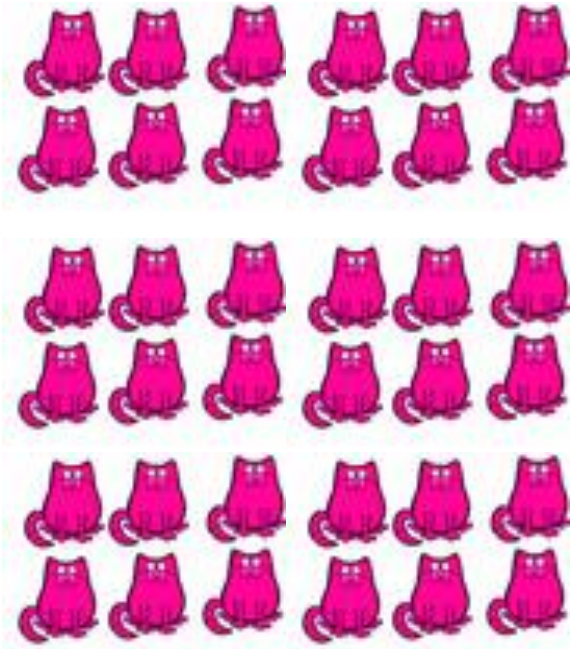 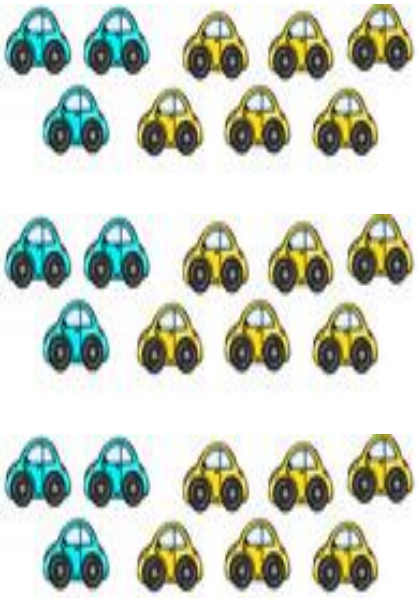